Name .....

Operations and Algebraic Thinking

1.OA.6

Lesson 5

Make 10 to Subtract

My Homework

Homework Helper

eHelp

Need help? connectED.mcgraw-hill.com

You can make a 10 to subtract more easily.

14 − 8

4 4

14 − 4 = 10

10 − 4 = 6

So, 14 − 8 = 6.

Helpful Hint
Think 14 − 4 = 10.
So, break apart
8 as 4 and 4.

14 − 4 = 10 and
10 − 4 = 6

Practice

Take apart the number to make a 10. Then subtract.

1. 17 − 9

☐ ☐

17 − _____ = ☐

_____ − _____ = ☐

So, 17 − 9 = _____.

2. 13 − 7

☐ ☐

13 − _____ = ☐

_____ − _____ = ☐

So, 13 − 7 = _____.

Copyright © McGraw-Hill Education

Take apart the number to make a 10. Then subtract.

3. 11 − 2

11 − _____ = ☐

_____ − _____ = ☐

So, 11 − 2 = _____.

4. 16 − 8

16 − _____ = ☐

_____ − _____ = ☐

So, 16 − 8 = _____.

Brain Builders

Draw a picture to help you solve the problem.

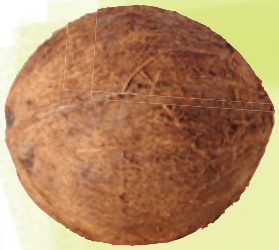

5. There are 18 coconuts on a tree. 9 coconuts fall off the tree. How many coconuts are still on the tree?

_____ coconuts

6.

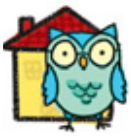

Test Practice Sadie collects 15 shells at the beach. She gives her brother 6 of them. How many shells does Sadie have left?

18 shells ○ 12 shells ○ 11 shells ○ 9 shells ○

Math at Home Write 13 − 8 = ___ on a piece of paper. Have your child use buttons or marbles to help him or her subtract.

Copyright © McGraw-Hill Education lynx/iconotec.com/Glow Images